What's the time?

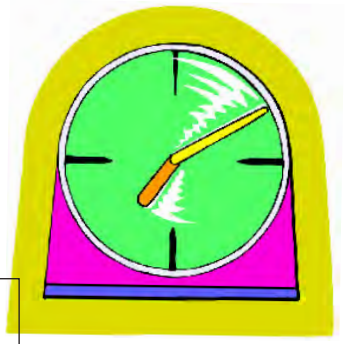

1

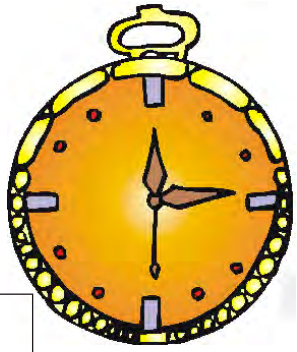

2

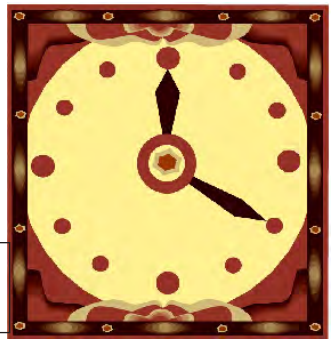

3

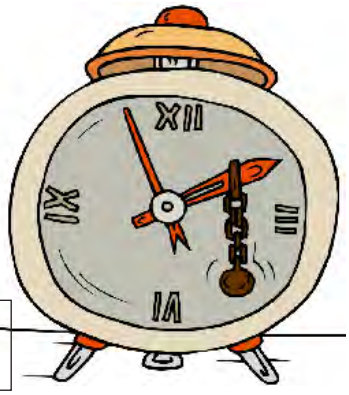

4

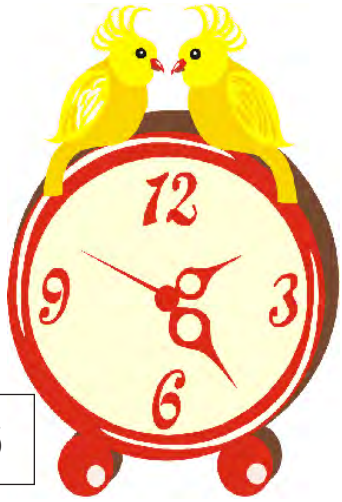

5

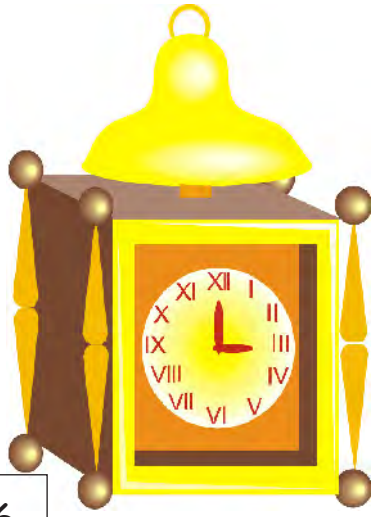

6

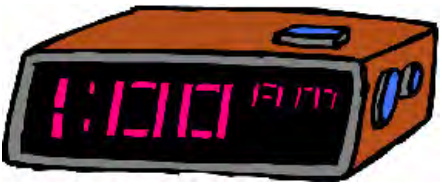

7

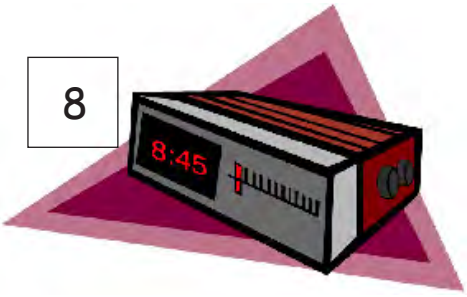

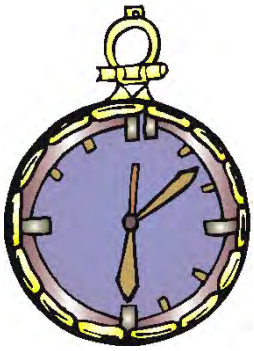

8

It's twenty past twelve. ____
It's ten past seven. ____
It's five to two. ____
It's half past one. ____
It's quarter to nine. ____
It's quarter past twelve. ____
It's one o'clock. ____
It's twenty-five past two. ____
It's three o'clock. ____

9

JI © Aduis